Nombre_____

¿Cuántos? Escribe el resultado de la suma en la linea y en el renglón.

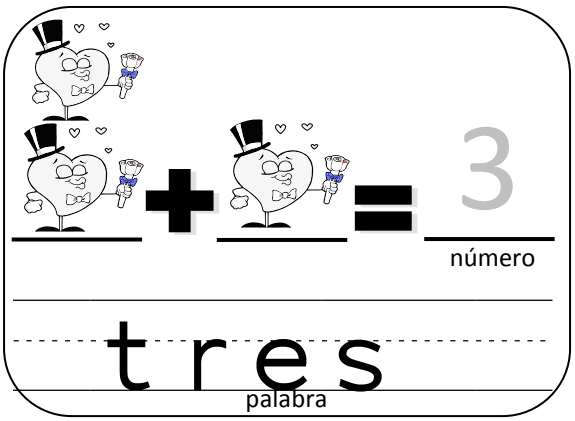

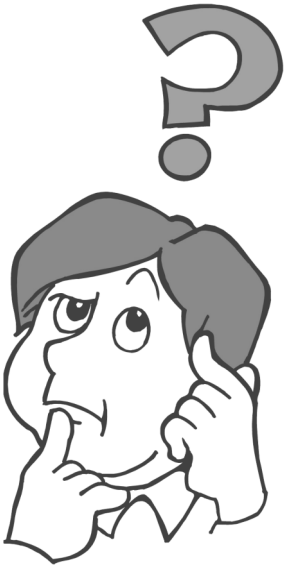

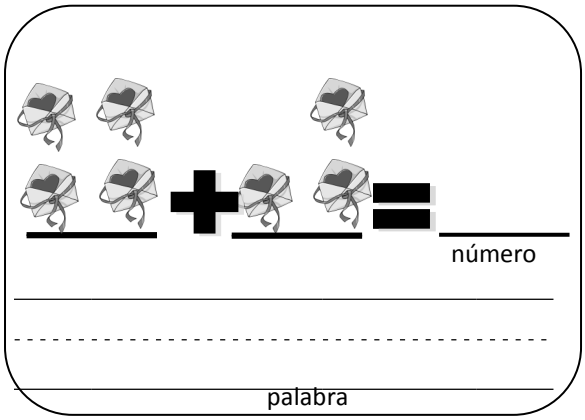

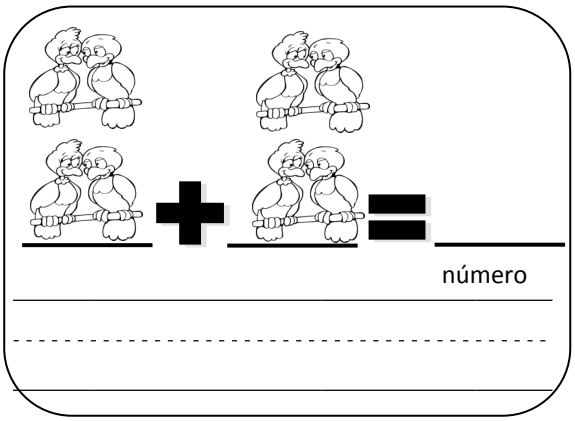

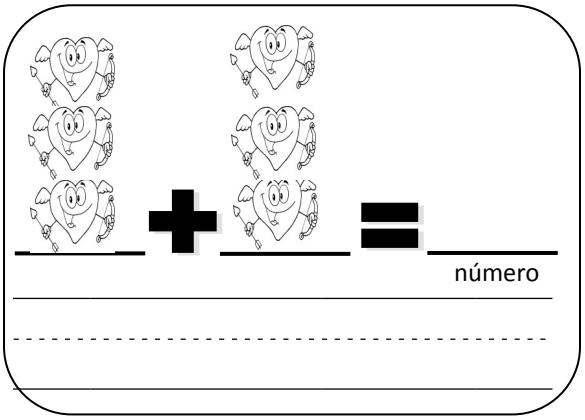

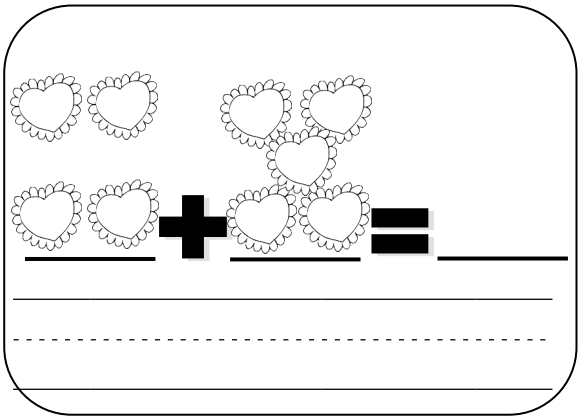

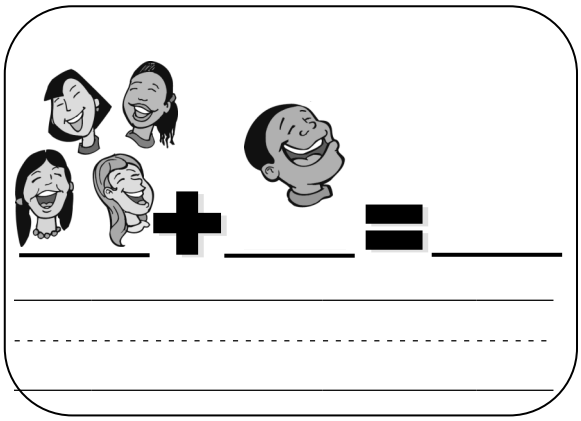

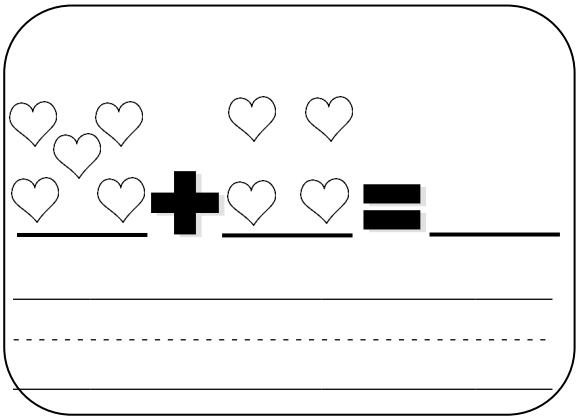

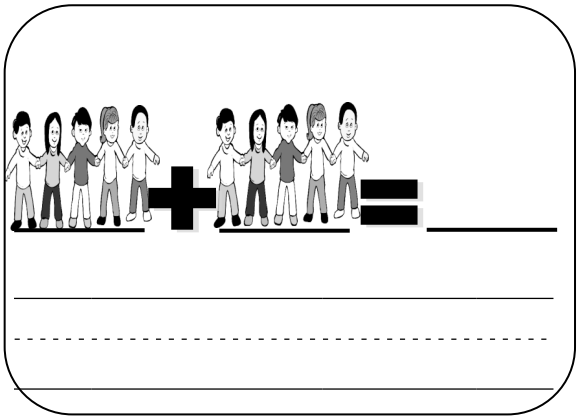

cero=0

uno=1

dos=2

tres=3

cuatro=4

cinco=5

seis=6

siete=7

ocho=8

nueve=9

diez=10

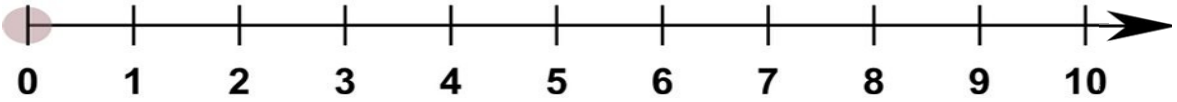

thelearningpatio.com