Name_____

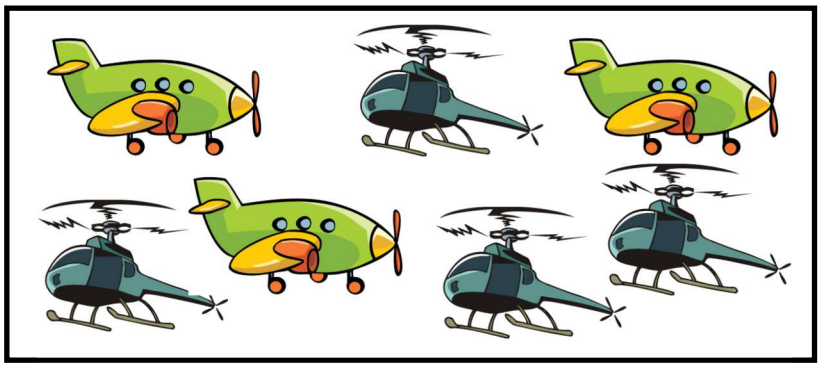

Look at the picture and analyze the graphs below.

Fill in the circle of the graph that shows the number of airplanes and helicopters.

A. ◯

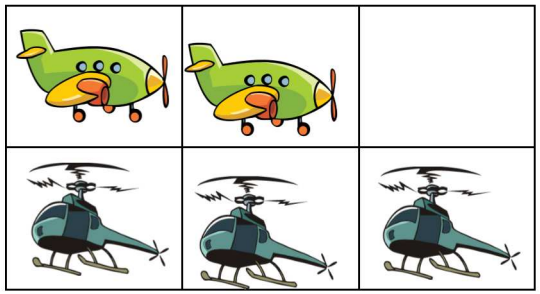

B. ◯

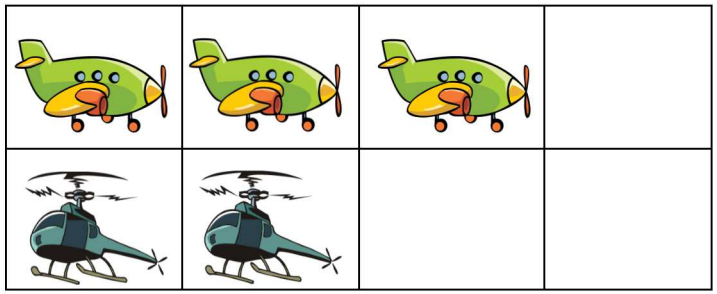

C. ◯

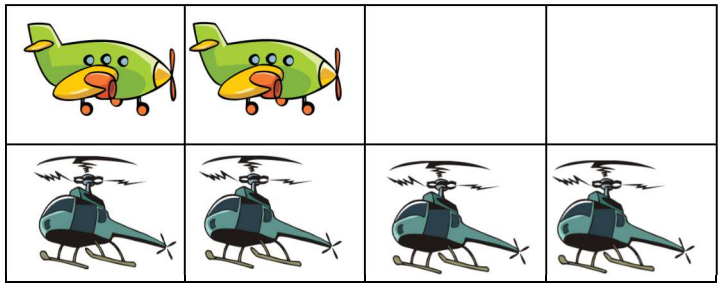

Look at the graphs and answer the questions.

1. Which graphs have one more 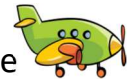 than 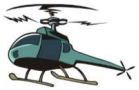 ?

◯ A and B

◯ B and C

◯ C and A

◯ None

2. Which graph has three helicopters?

◯ A

◯ B

◯ C

◯ A and B

3. Which graph has the same amount?

◯ A

◯ B

◯ C

◯ None

©The Learning Patio