Name_____

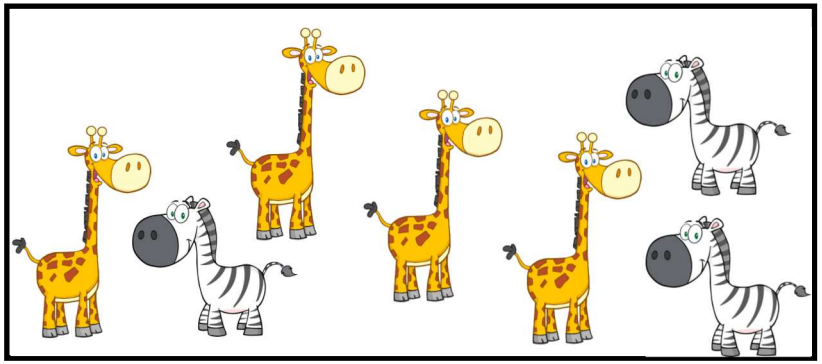

Look at the picture and analyze the graphs below.

Fill in the circle of the graph that shows the number of zebras and giraffes.

A. ◯

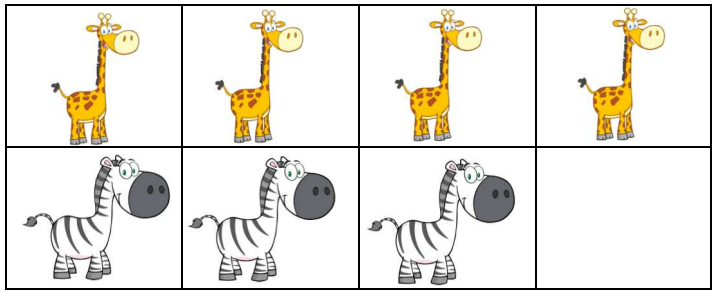

B. ◯

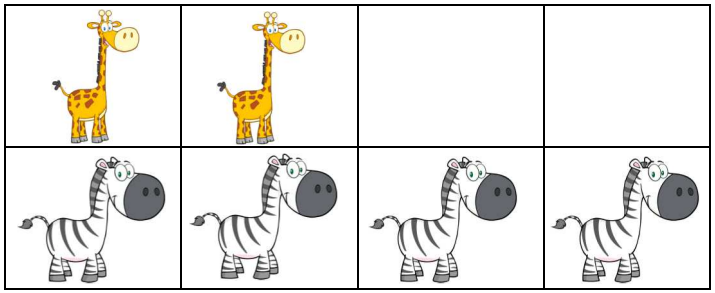

C. ◯

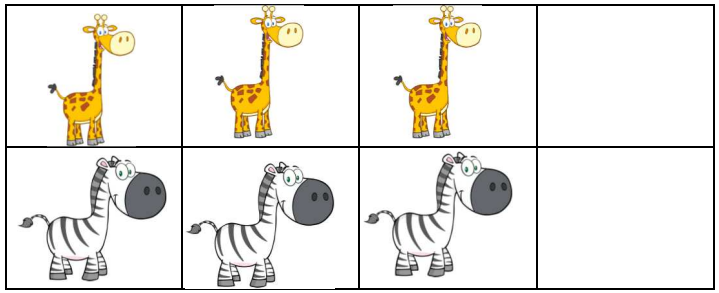

Look at the graphs and answer the questions.

1. Which graph has the most zebras?

◯ A

◯ B

◯ C

◯ A and B

2. Which graph has three giraffes and three zebras

◯ A

◯ B

◯ C

◯ A and B

3. Which graph has the same amount?

◯ A

◯ B

◯ C

◯ A and B

©The Learning Patio