Name_____

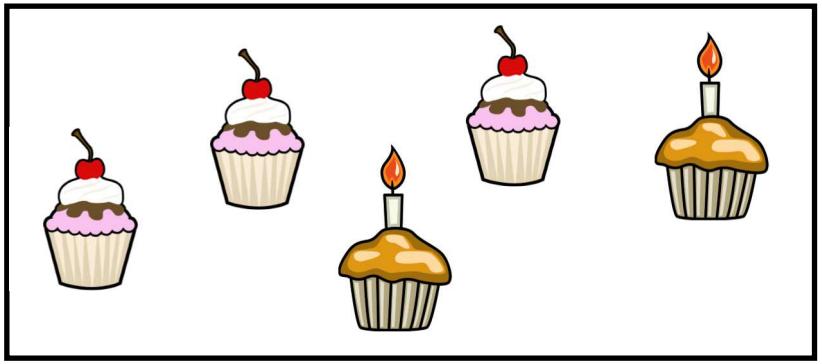

Look at the picture and analyse the graphs below.

Fill in the circle of the graph that shows the number of cupcakes.

A. ◯

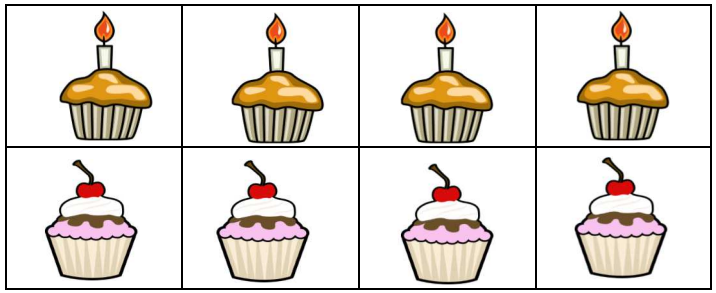

B. ◯

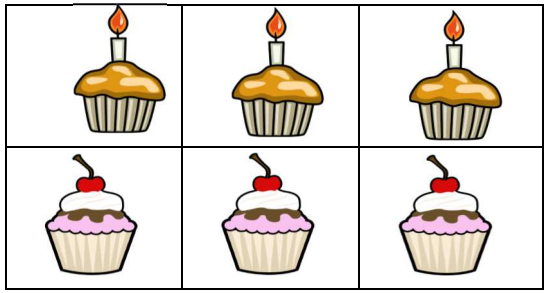

C. ◯

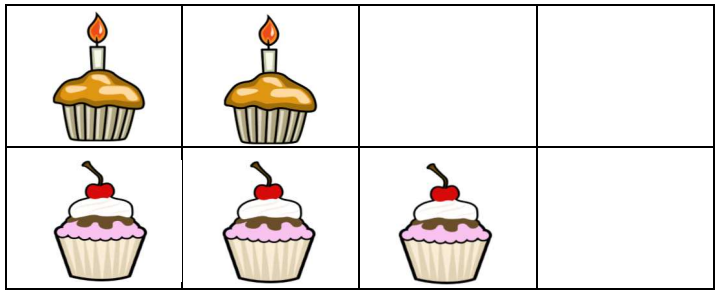

Look at the graphs and answer the questions.

1. Which graph has the same amount?
   - ◯ A and C
   - ◯ B and A
   - ◯ All of them
   - ◯ None of them

2. Which graph has a total of 5 cupcakes?
   - ◯ A
   - ◯ B
   - ◯ C
   - ◯ A and B

3. Which graph has the least amount of cupcakes?
   - ◯ A
   - ◯ B
   - ◯ C
   - ◯ A and B

©The Learning Patio