Name_____

Fraction Practice

Write the correct fraction for each set of equal figures.

$\frac{2}{3}$ $\frac{1}{3}$ $\frac{3}{5}$ $\frac{4}{5}$

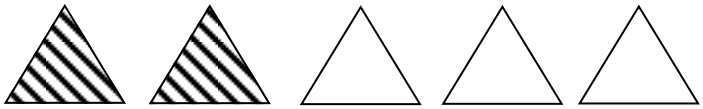

$\frac{2}{5}$

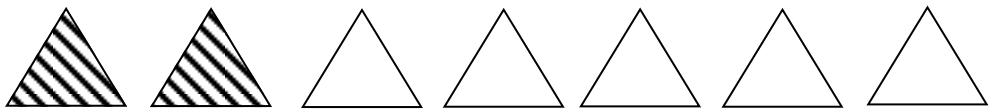

$\frac{\quad}{\quad}$

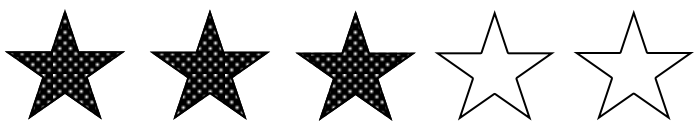

$\frac{\quad}{\quad}$

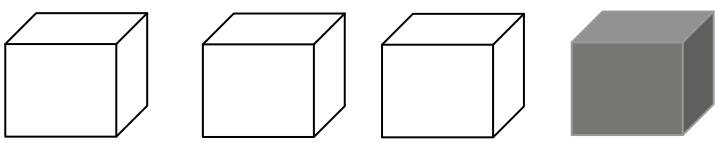

$\frac{\quad}{\quad}$

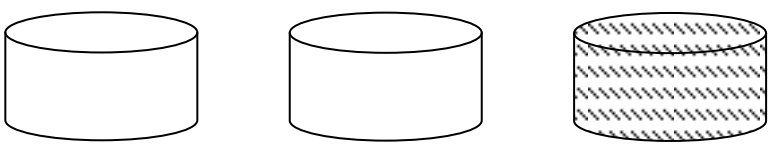

$\frac{\quad}{\quad}$

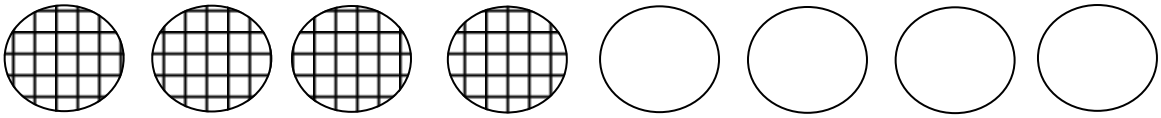

$\frac{\quad}{\quad}$

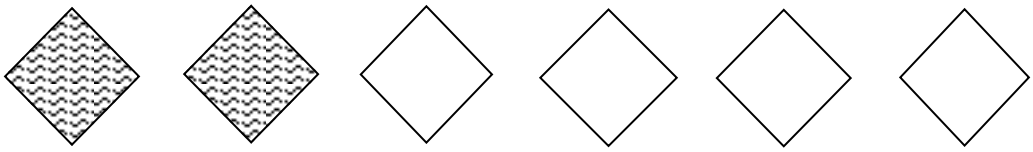

$\frac{\quad}{\quad}$

© thelearningpatio.com