Name_____

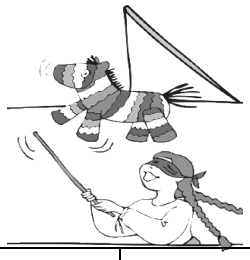

Each picture shows 1 item in the piñata

Total:

apples								_____
candies								_____
peanuts								_____
coins								_____

1. How many _____ are there in the _____ ?_____
   apples piñata

2. How many _____ are there in the _____ ?_____
   candies piñata

3. How many _____ are there in the _____ ?_____
   coins piñata

4. How many more _____ than _____ ?_____

5. How many more _____ than _____ ?_____

6. How many more _____ than _____ ?_____