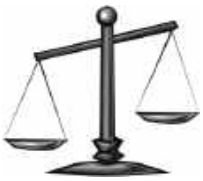

Nombre:_____

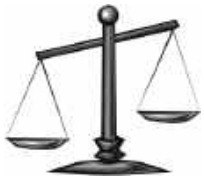

¿Cuál pesa más?

Rellena el círculo de la cosa que pesa más.

1.

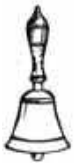
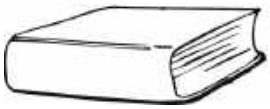
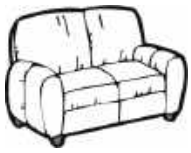
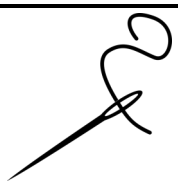

2.

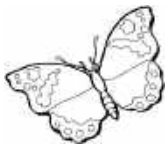
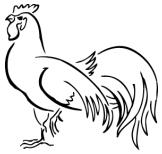
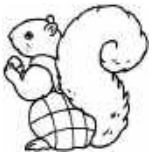
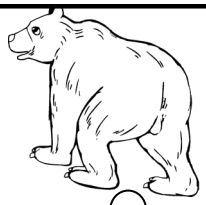

3.

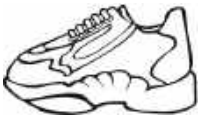
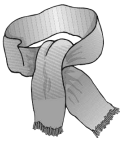
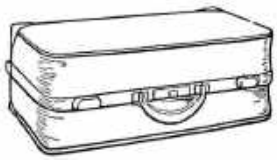
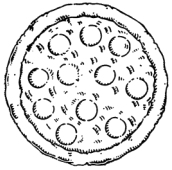

4.

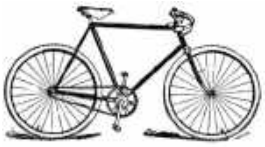
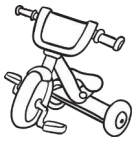
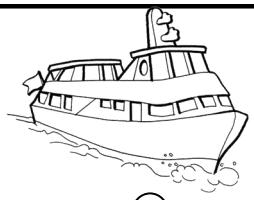
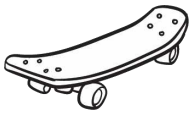

5.

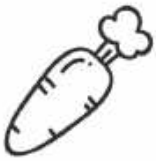
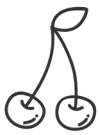
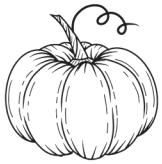
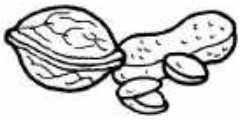

© thelearningpatio.com