Name_____

Look at the graphs and answer the questions.

1. Which graph has 2 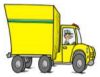 more than 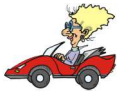 ?

   ◯ A

   ◯ B

   ◯ C

   ◯ A and B

2. Which graph has 1 car and 2 trucks?

   ◯ A

   ◯ B

   ◯ C

   ◯ A and B

3. Which graph has the same amount?

   ◯ A

   ◯ B

   ◯ C

   ◯ A and B

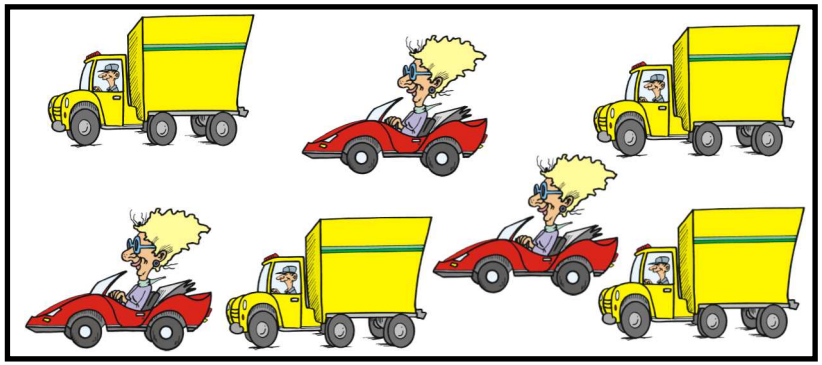

Look at the picture and analyze the graphs below.

Fill in the circle of the graph that shows the number of cars and trucks.

A. ◯

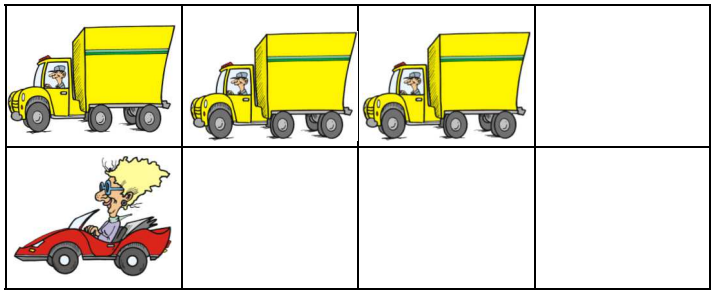

B. ◯

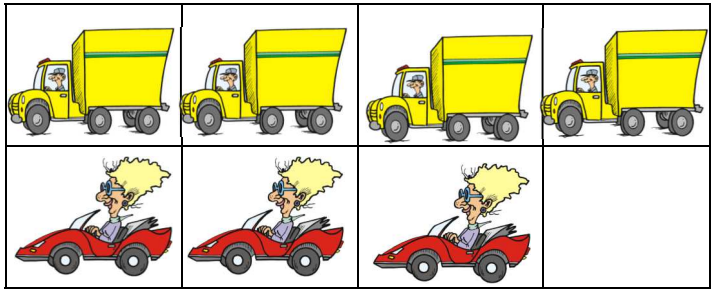

C. ◯

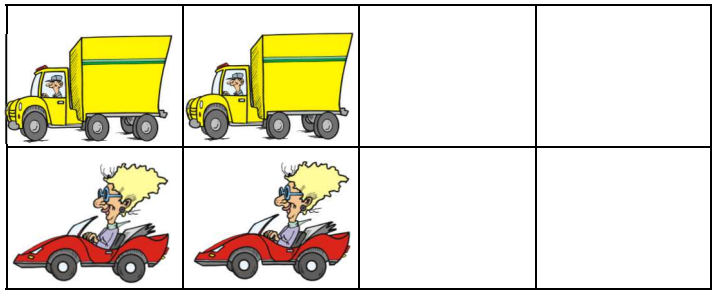

©The Learning Patio