Name_____

Look at the graphs and answer the questions.

1. Which graph has one 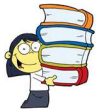 more than 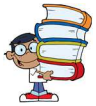 ?

   ◯ A

   ◯ B

   ◯ C

   ◯ A and B

2. Which graph has two girls and two boys?

   ◯ A

   ◯ B

   ◯ C

   ◯ A and B

3. Which graph has the same amount?

   ◯ A and C

   ◯ B and A

   ◯ C and B

   ◯ A and B

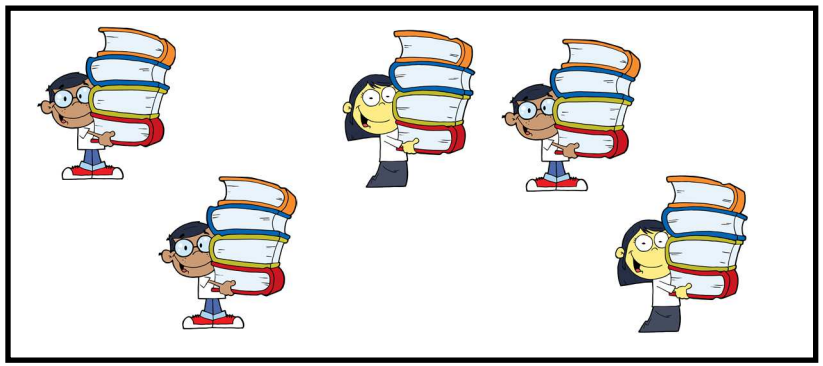

Look at the picture and analyze the graphs below.

Fill in the circle of the graph that shows the number of boys and girls.

A. ◯

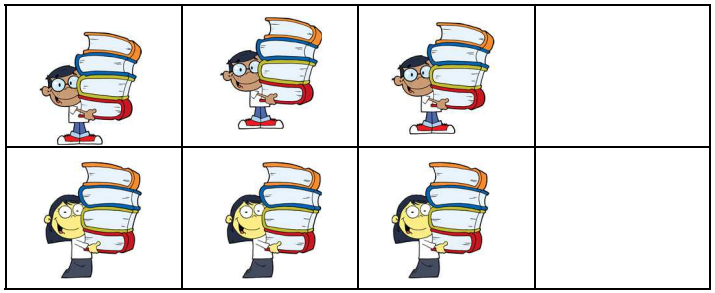

B. ◯

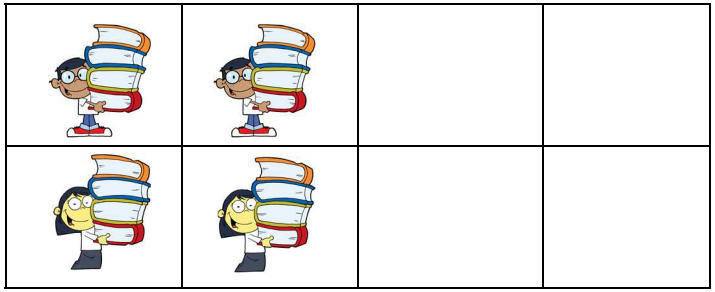

C. ◯

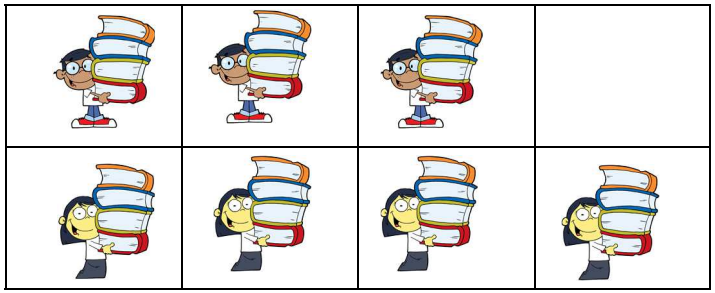

©The Learning Patio